Q1.

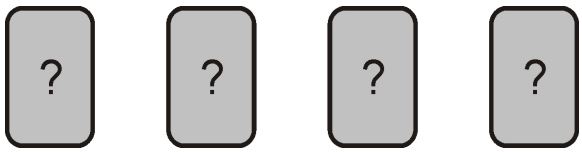

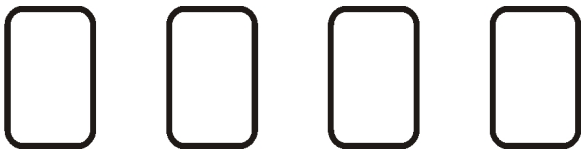

Debbie has a pack of cards numbered from 1 to 20

She picks four different number cards.

Exactly three of the four numbers are multiples of 5

Exactly three of the four numbers are even numbers.

All four of the numbers add up to less than 40

Write what the numbers could be.

1 mark

Q1.

2 5 10 20

OR

4 5 10 20

Accept the four numbers listed in any order.

U1

[1]